Identifying rotational symmetry

Grade 4 Geometry Worksheet

Check the boxes of the shapes that have rotational symmetry.

☐ 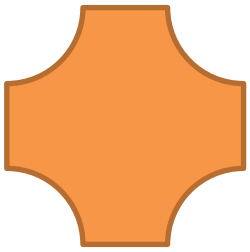	☐ 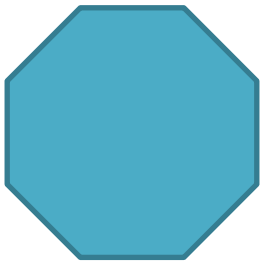
☐ 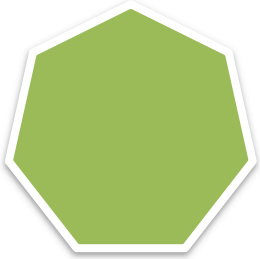	☐ 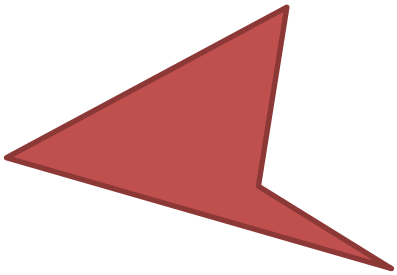
☐ 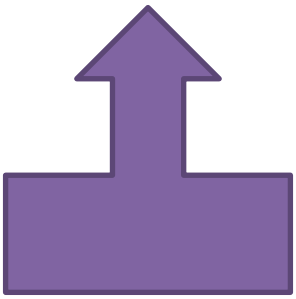	☐ 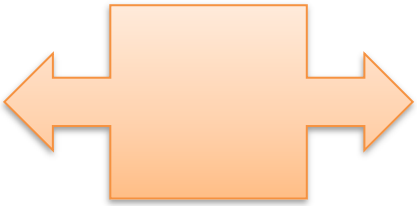
☐ 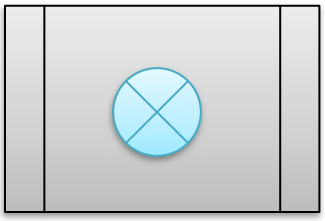	☐ 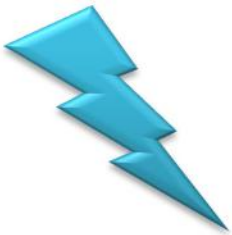

© www.k5learning.com

Answers

☑ 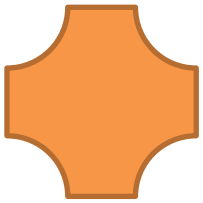	☑ 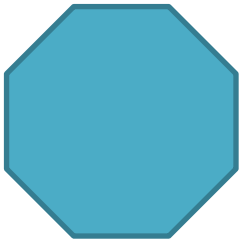
☑ 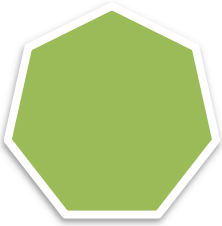	☐ 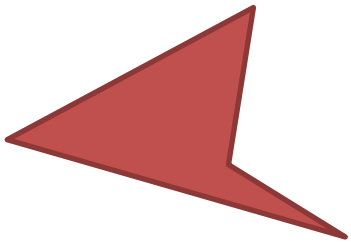
☐ 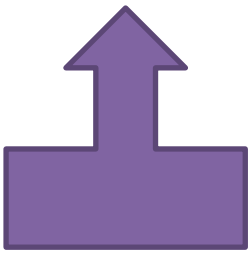	☑ 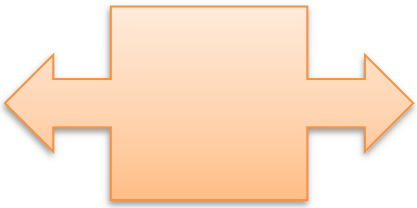
☑ 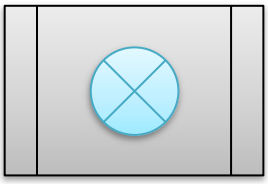	☐ 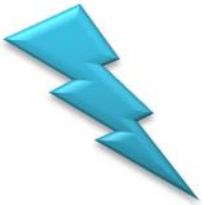

© www.k5learning.com