Classifying triangles

Grade 4 Geometry Worksheet

On each triangle, mark all equal sides or equal angles.
Then, classify each triangle as **equilateral**, **isosceles**, **scalene** or **right**.

1)

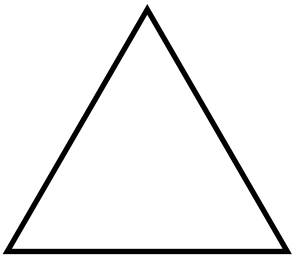

_____

2)

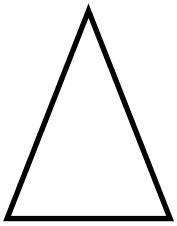

_____

3)

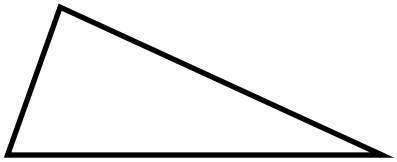

_____

4)

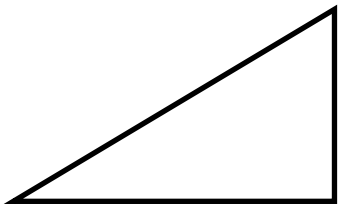

_____

5)

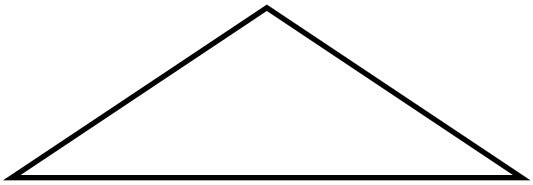

_____

6)

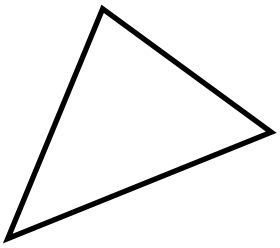

_____

7)

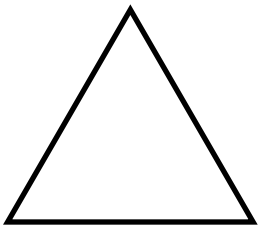

_____

8)

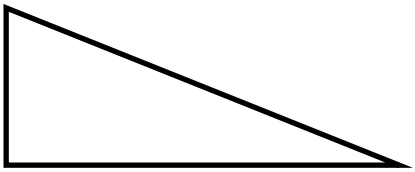

_____

© www.k5learning.com

Answers

1)

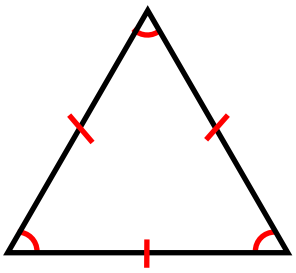

Equilateral triangle

2)

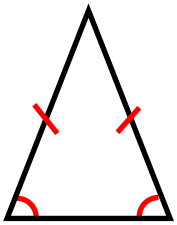

Isosceles triangle

3)

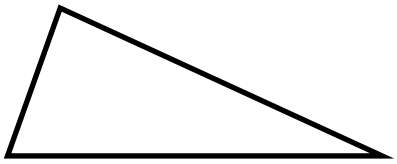

Scalene triangle

4)

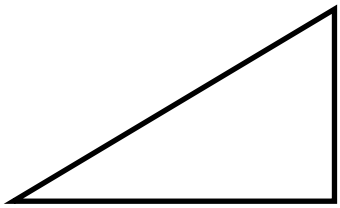

Right triangle

5)

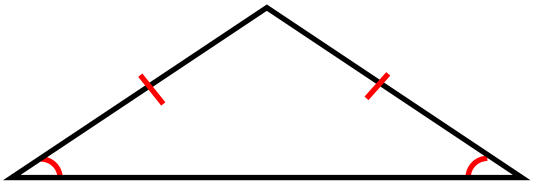

Isosceles triangle

6)

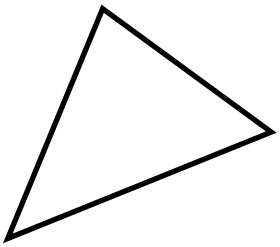

Scalene triangle

7)

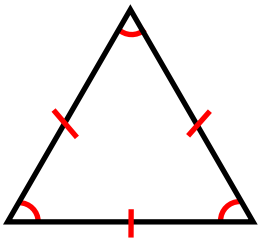

Equilateral triangle

8)

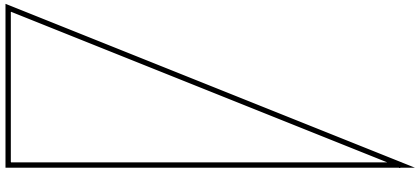

Right triangle

© www.k5learning.com